Count the Dogs

Count the number of dogs

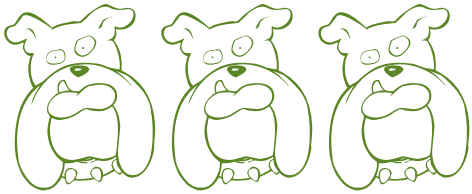	3
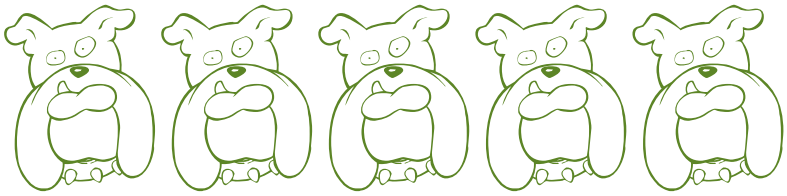	
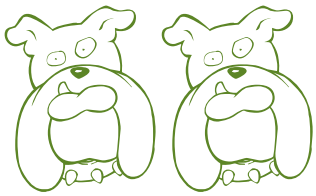	
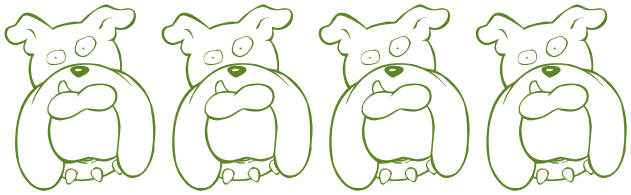	
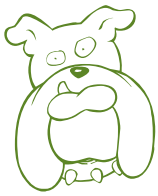	

Answer sheet on page 2

© 2012 kindergartenmathworksheets.org | website http://kindergartenmathworksheets.org

Count the Dogs

Answer Sheet

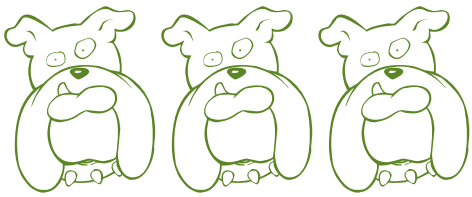	3
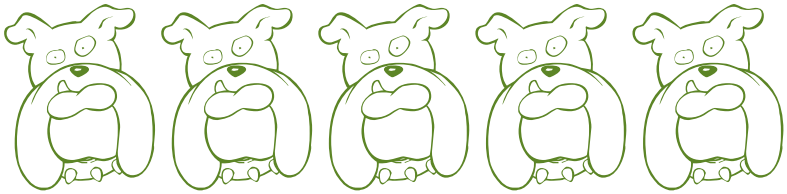	5
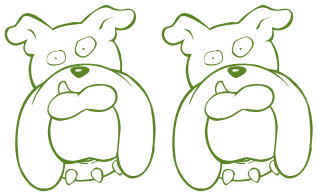	2
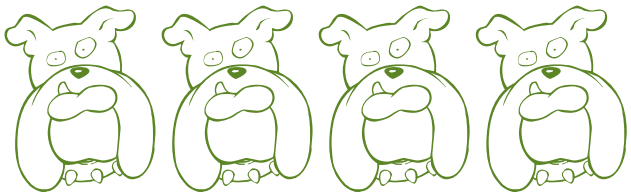	4
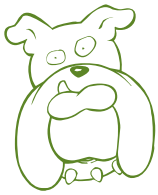	1

© 2012 kindergartenmathworksheets.org | website http://kindergartenmathworksheets.org