Count the Frogs

Count the number of frogs

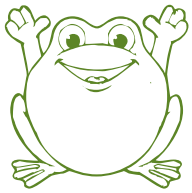	2
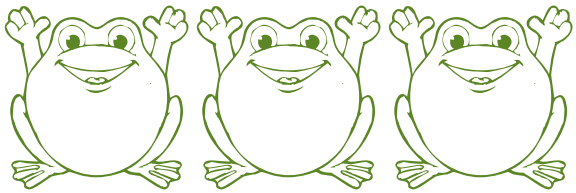	
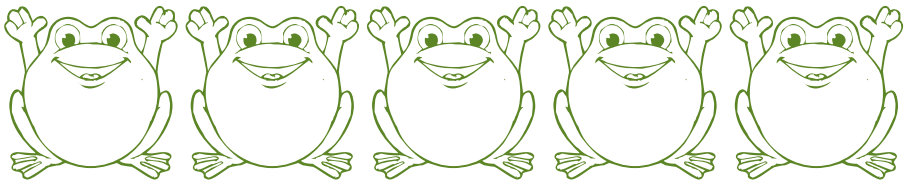	
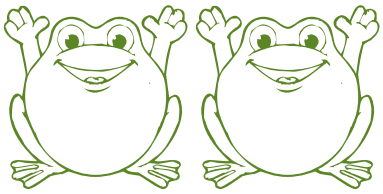	
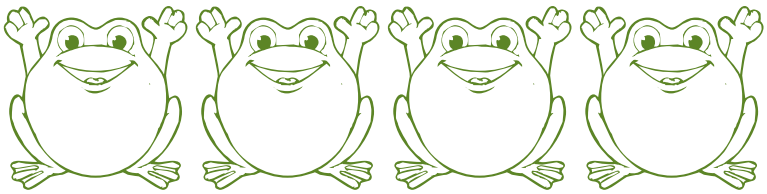	

Answer sheet on page 2

© 2012 kindergartenmathworksheets.org | website http://kindergartenmathworksheets.org

Count the Frogs

Answer Sheet

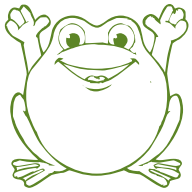	1
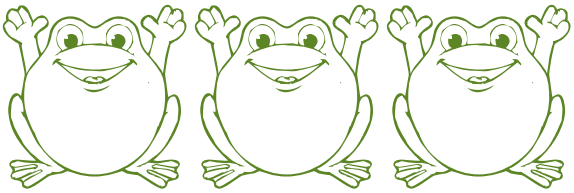	3
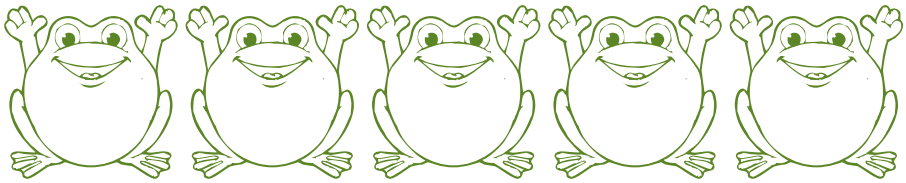	5
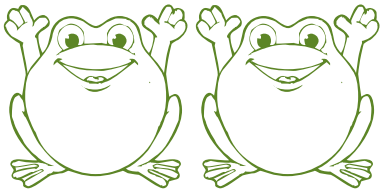	2
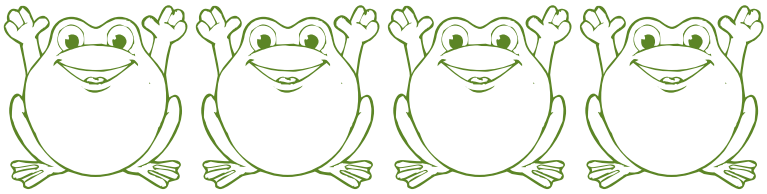	4

© 2012 kindergartenmathworksheets.org | website http://kindergartenmathworksheets.org